Mathe-Kartei ZR 6

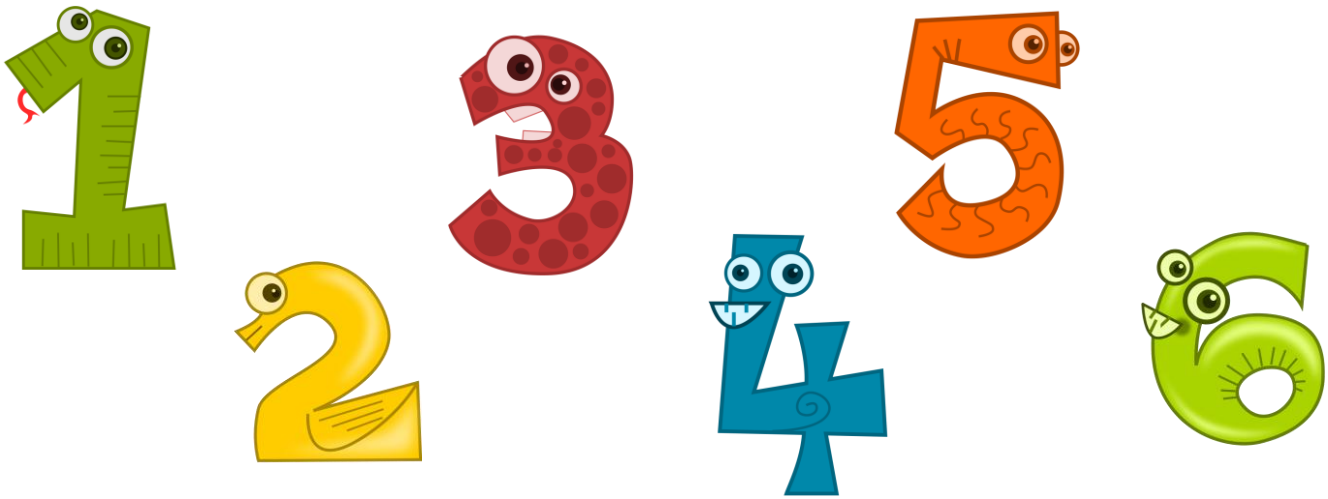

www.materialwerkstatt.blogspot.de Illustrationen: openclipart.org (horse50) Schrift: Gruschudru

Verbinde.

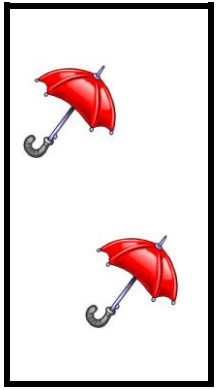

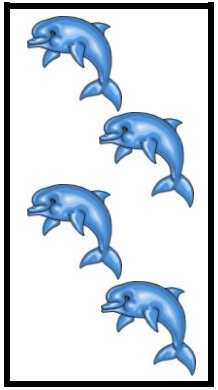

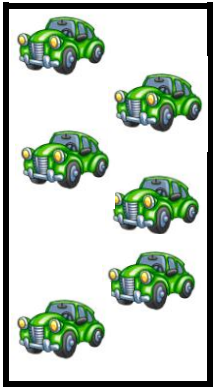

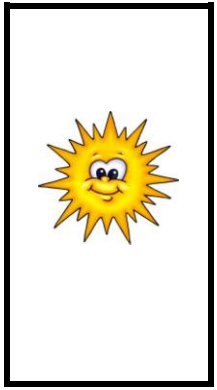

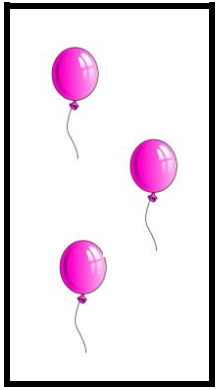

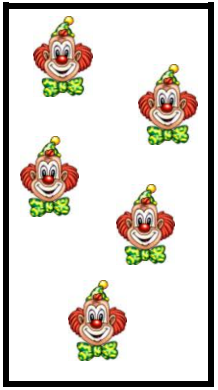

1

4 6 2 5 1 3

Verbinde.

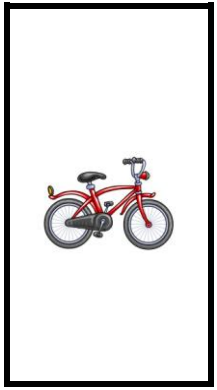

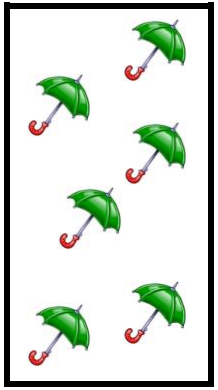

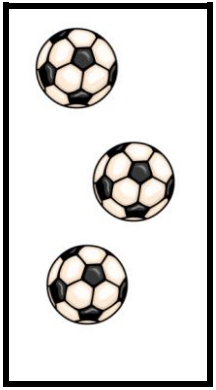

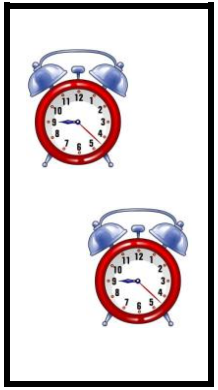

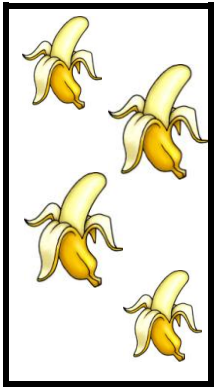

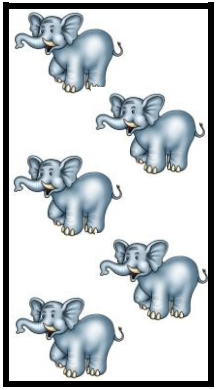

2

3 1 6 5 2 4

Schreibe die Zahl.

3

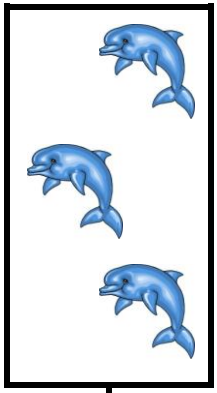

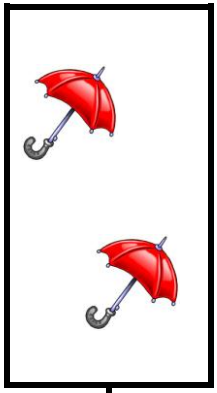

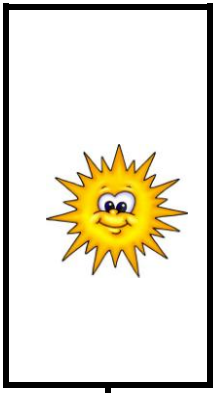

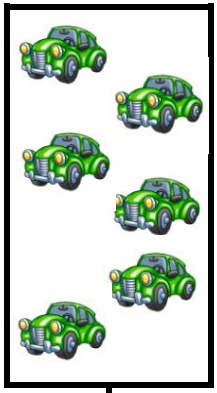

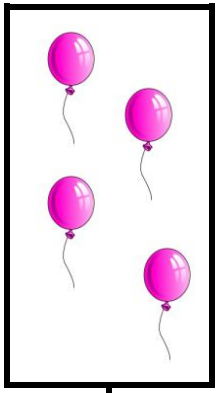

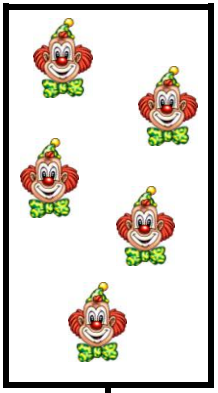

Schreibe die Zahl.

4

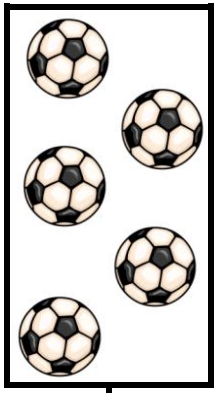

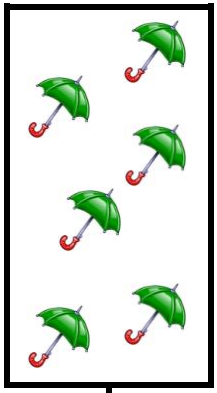

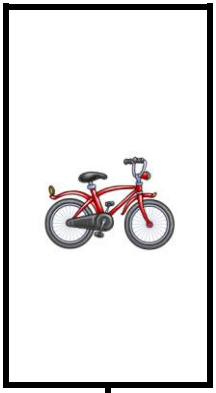

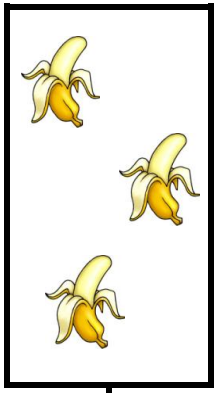

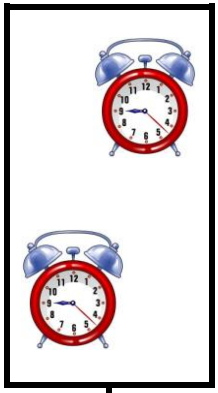

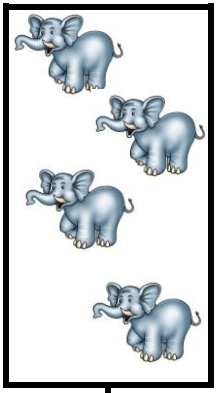

Fülle die Tabelle.

5

	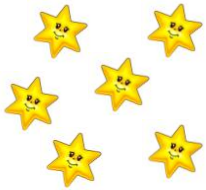				
III					II
		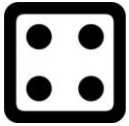		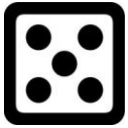	
3			1		

Fülle die Tabelle.

6

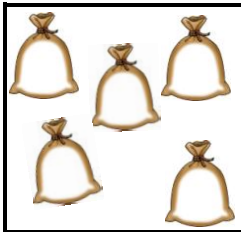					
		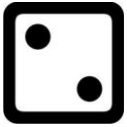			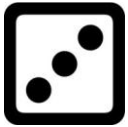
	4		6		

Zahlenreihe

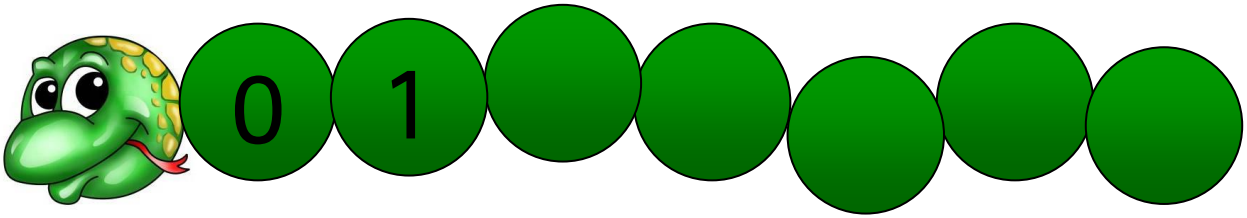

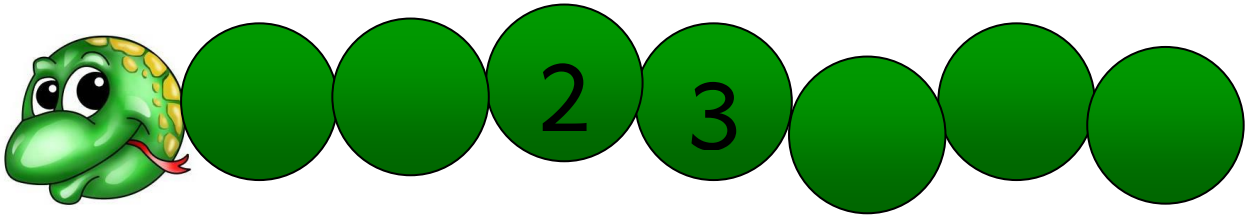

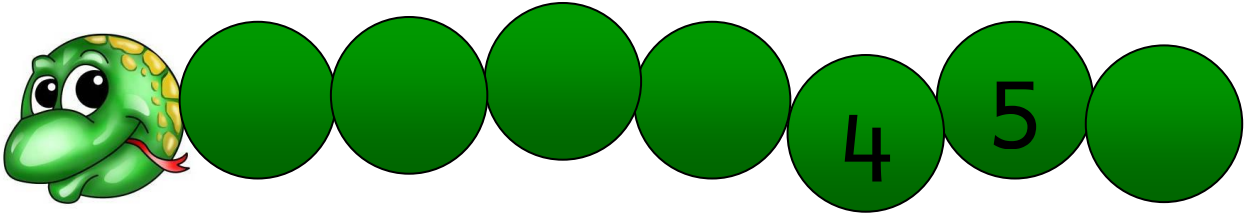

Zahlenreihe

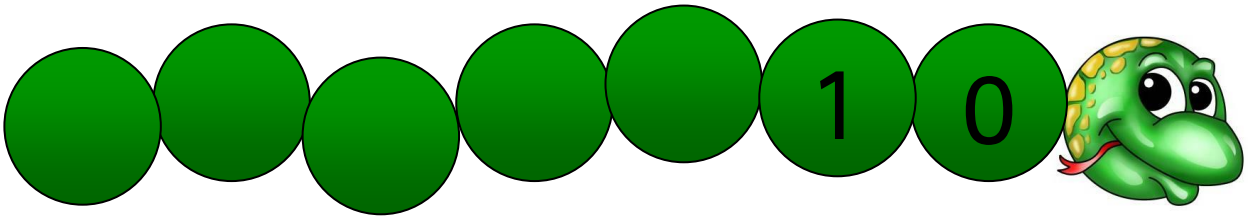

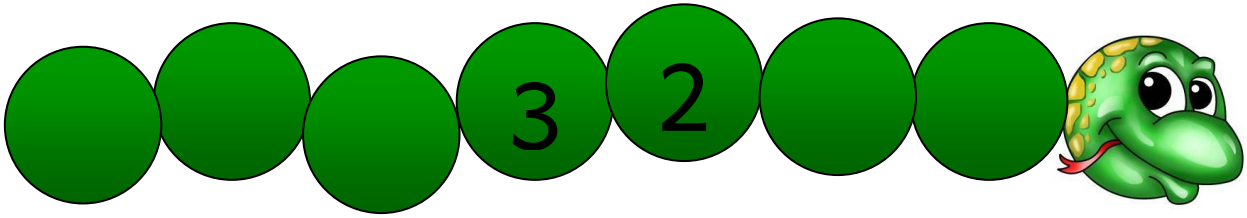

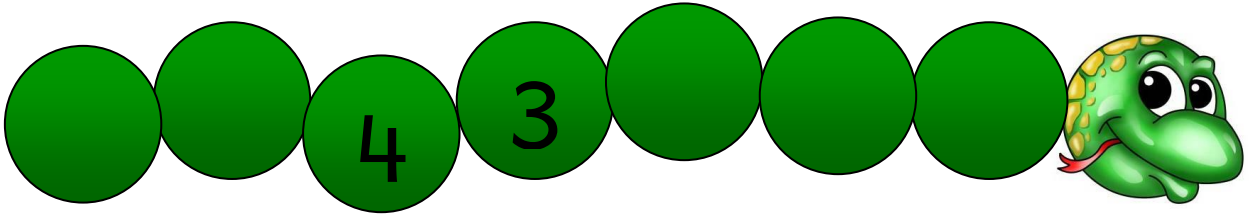

Zahlenreihe

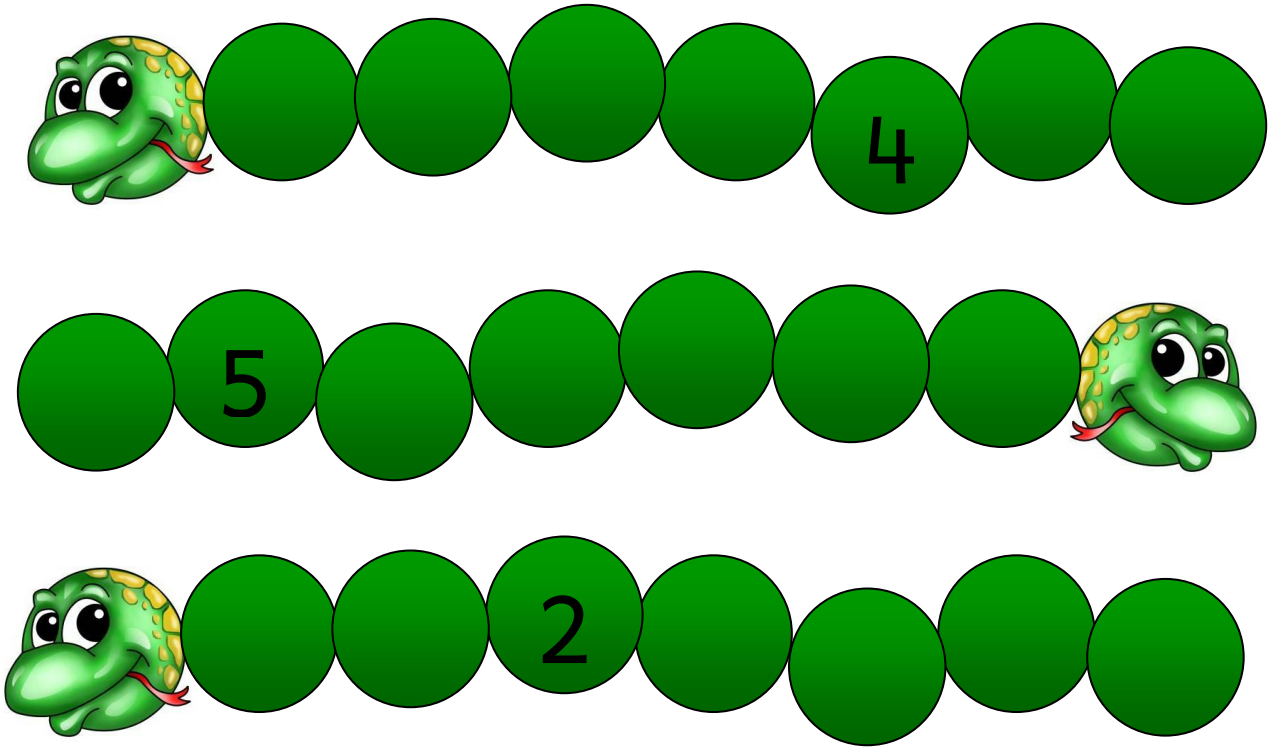

Zahlenreihe

10

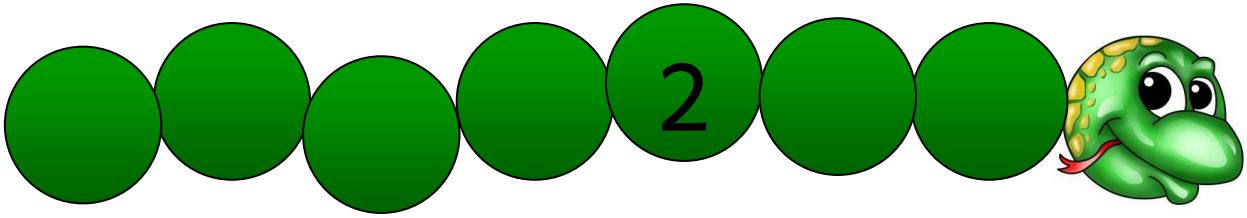

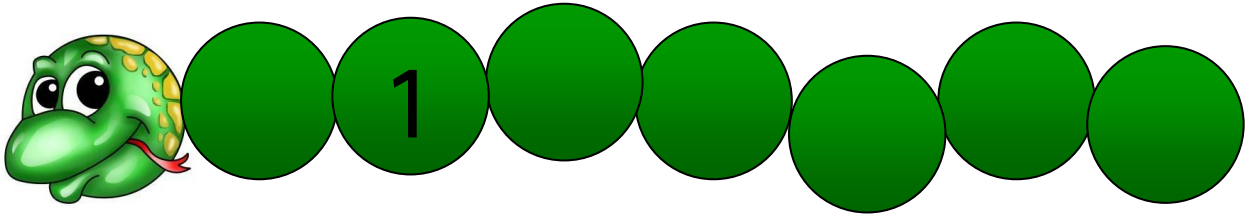

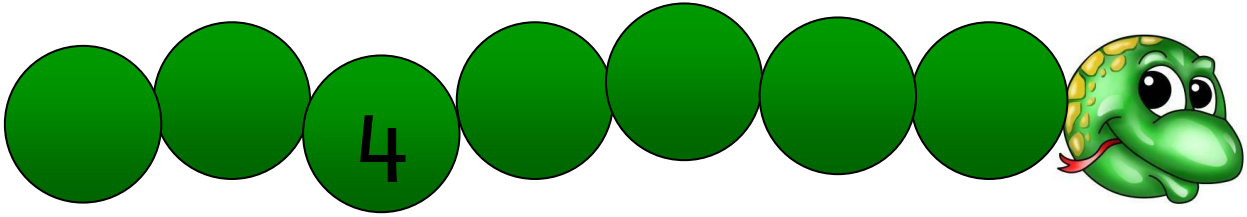

Nachbarzahlen

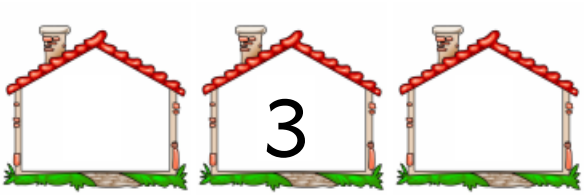

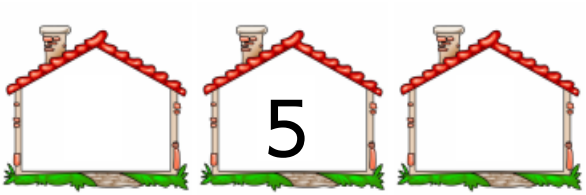

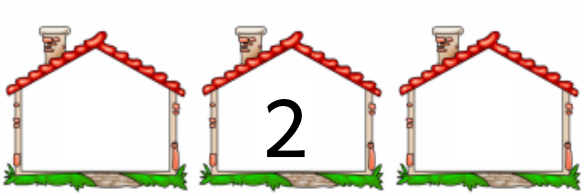

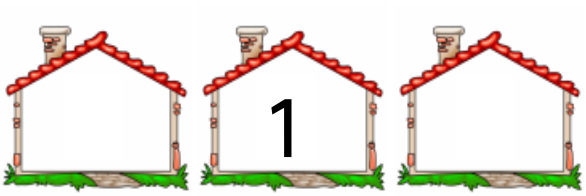

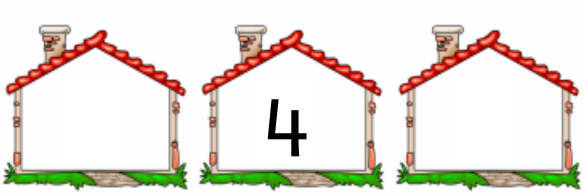

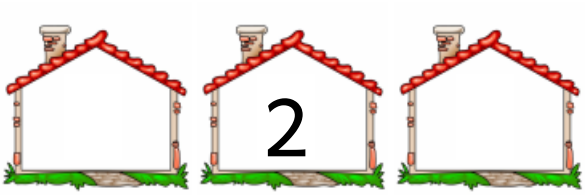

Nachbarzahlen

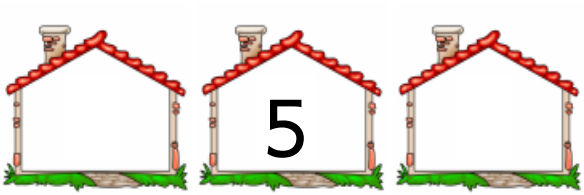

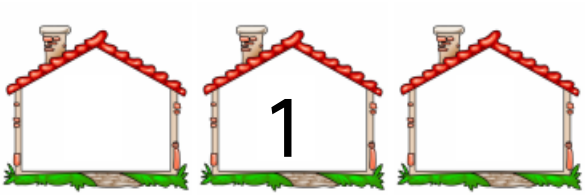

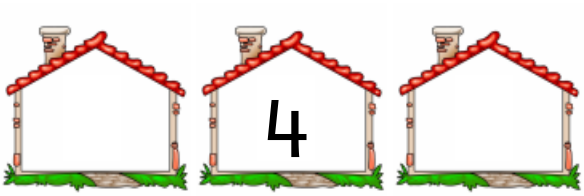

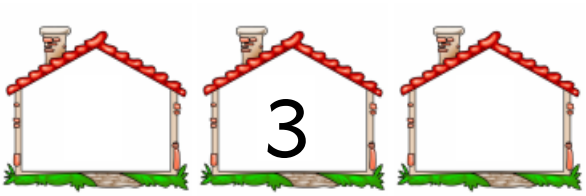

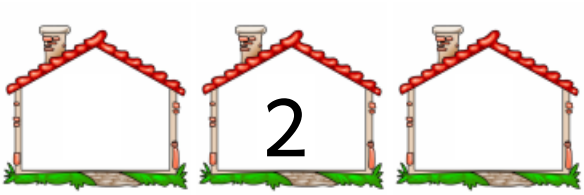

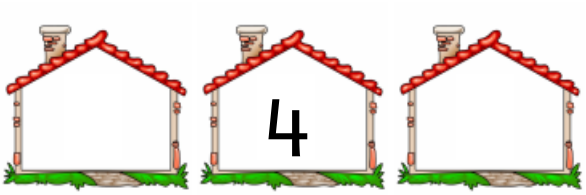

Nachbarzahlen

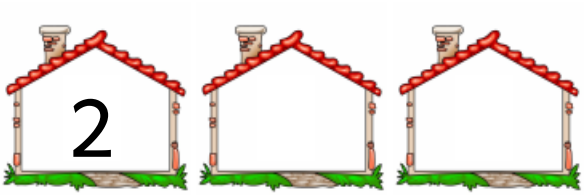

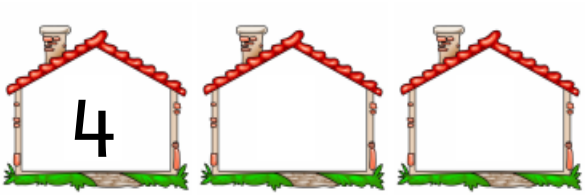

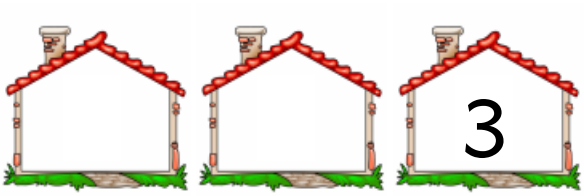

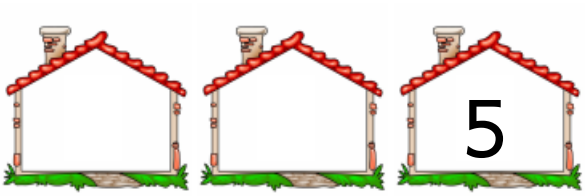

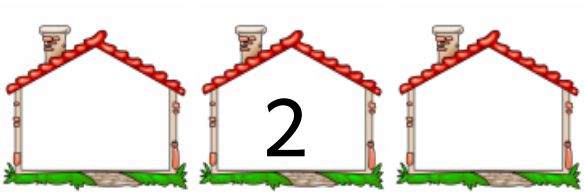

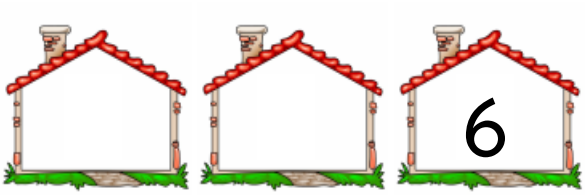

Nachbarzahlen

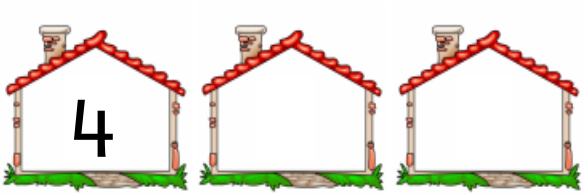

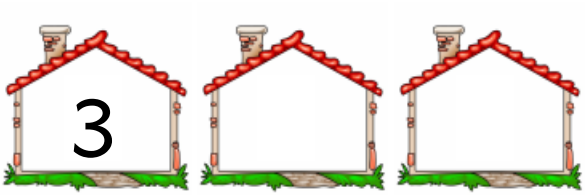

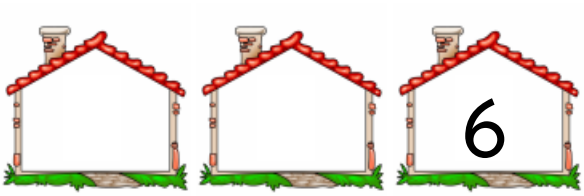

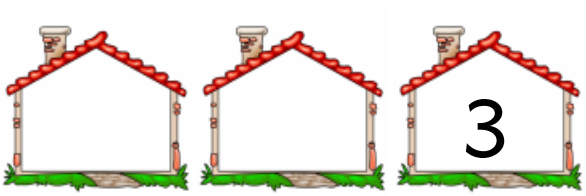

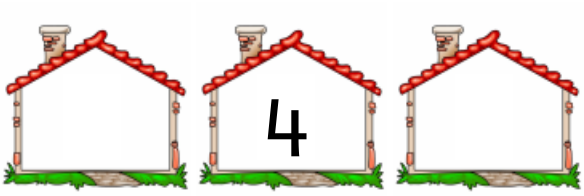

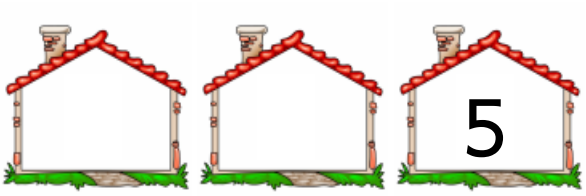

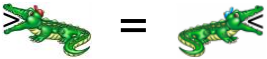

15

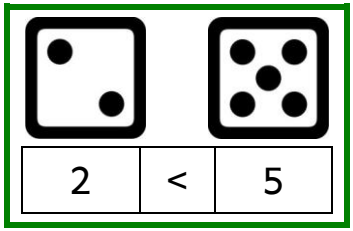

2	<	5

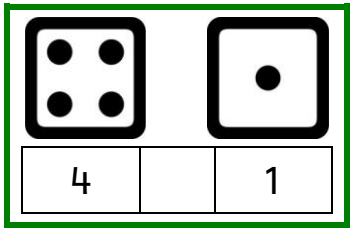

4		1

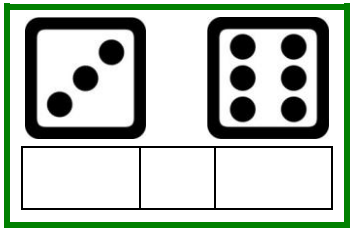

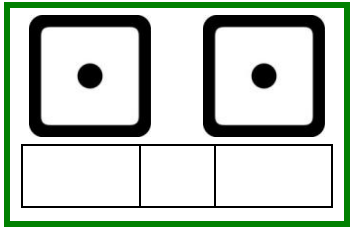

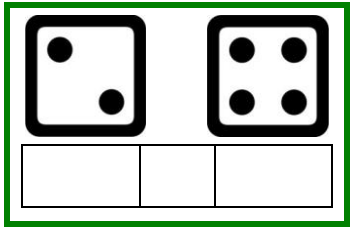

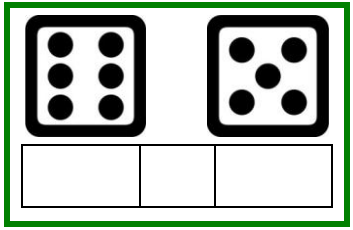

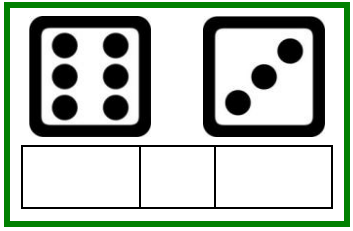

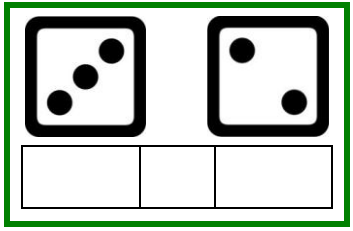

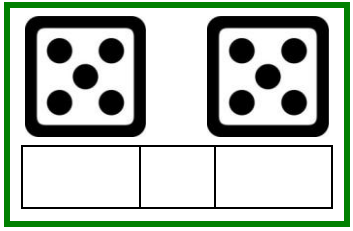

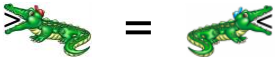

16

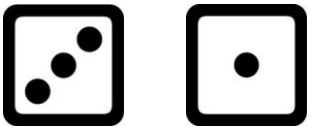

3	>	1

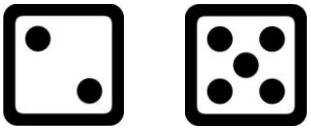

2		5

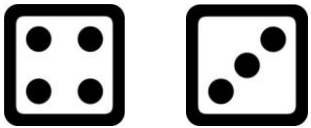

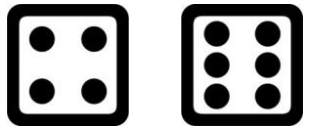

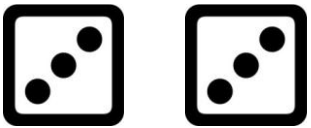

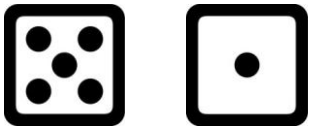

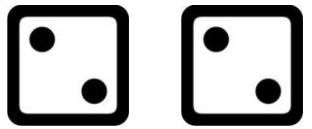

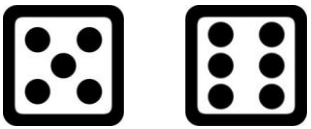

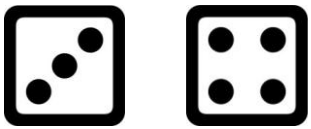

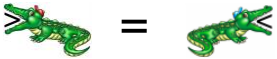

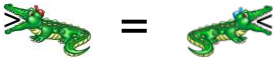

17

2 ☐ 3	1 ☐ 4	0 ☐ 0	5 ☐ 2
5 ☐ 3	3 ☐ 6	4 ☐ 3	0 ☐ 6
4 ☐ 2	5 ☐ 5	1 ☐ 6	2 ☐ 2
6 ☐ 5	2 ☐ 1	3 ☐ 3	4 ☐ 5

5 > ☐	2 < ☐	5 < ☐	4 > ☐
0 < ☐	4 = ☐	3 < ☐	6 > ☐

18

5 ☐ 4	2 ☐ 2	3 ☐ 1	6 ☐ 5
2 ☐ 3	5 ☐ 0	1 ☐ 5	4 ☐ 4
5 ☐ 6	1 ☐ 2	4 ☐ 3	0 ☐ 2
3 ☐ 3	6 ☐ 4	5 ☐ 0	1 ☐ 3

3 > ☐	1 < ☐	4 = ☐	6 > ☐
2 < ☐	5 > ☐	3 < ☐	2 > ☐